Fractions: Halving Groups

Name:

Date:

Circle the groups which have been divided in half:

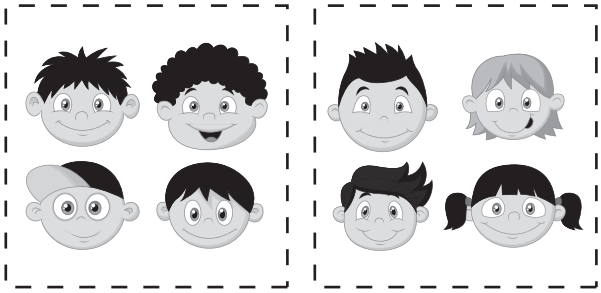

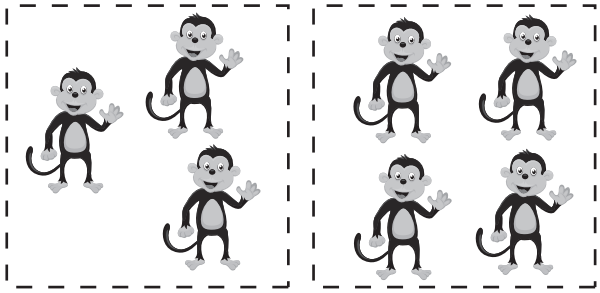

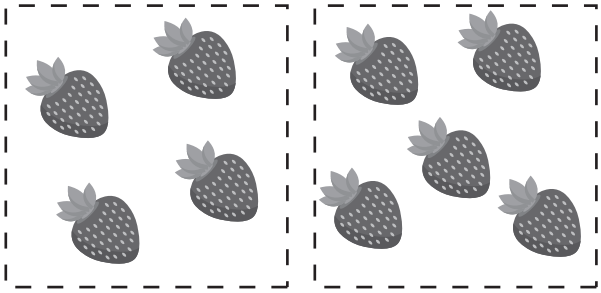

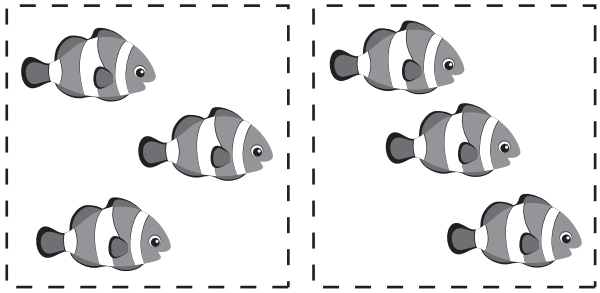

Draw a circle around half of each group:

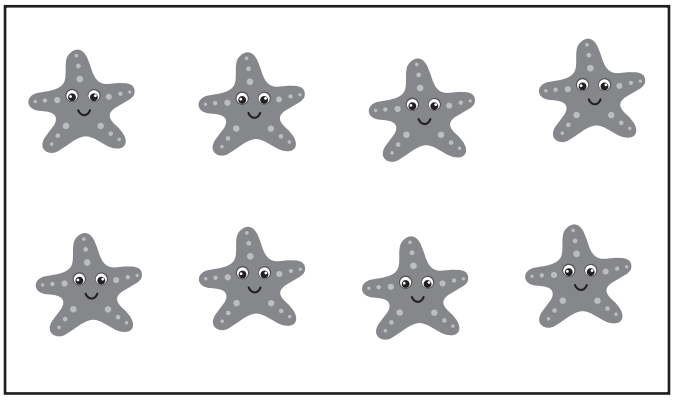

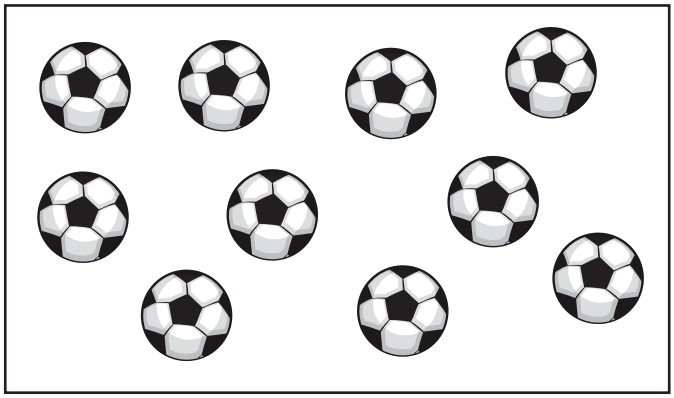

Six squares are divided in half. Draw the other half.

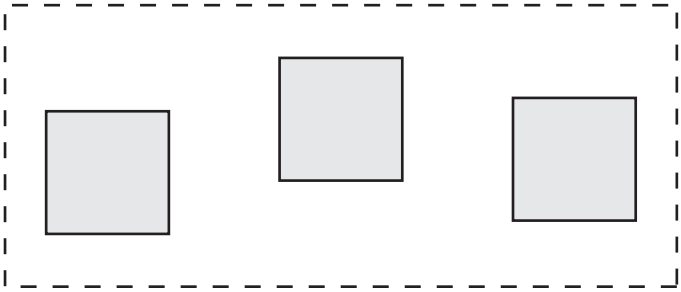

COPYRIGHT STUDYLADDER