Name:

1.

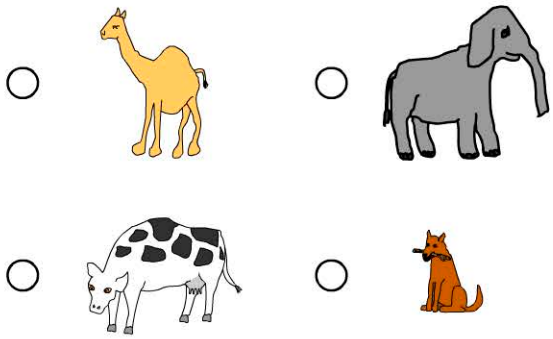

Which animal is the heaviest?

2.

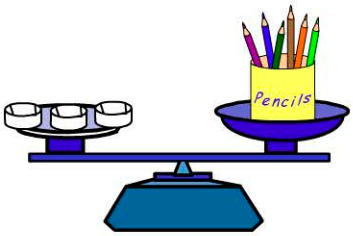

How many blocks weigh the same as the pencils and tin?

3.

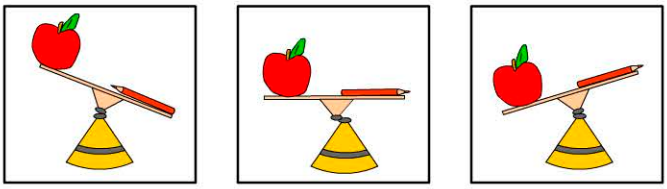

The apple weighs more than the pencil. Which picture is correct?

4.

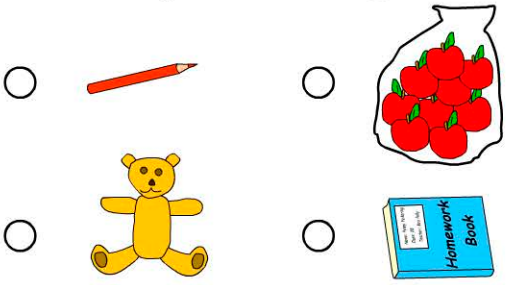

Which object is the lightest?

5.

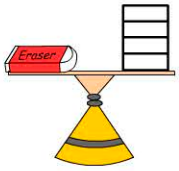

How many blocks weigh the same as the eraser?

2 4 6 8

6.

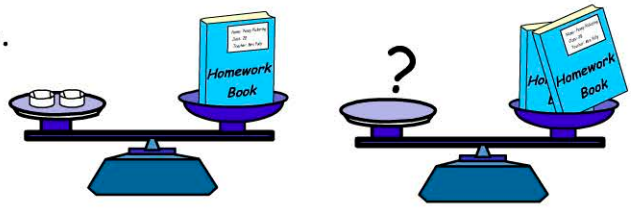

How many blocks weigh the same as 2 books?

1 block 3 blocks

2 blocks 4 blocks

7.

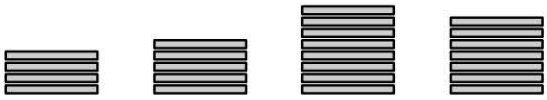

Which pile of coins weigh the most?

8.

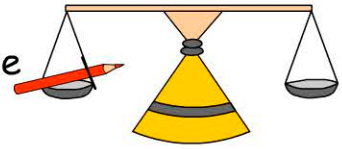

Which item will balance with the pencil?

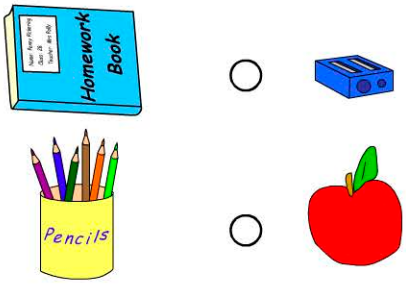

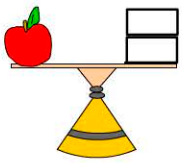

How many blocks weigh the same as 1 apple?

How many blocks weigh the same as 3 apples?

Copyright 2013 © Studyladder